Name_____

Fruit and Vegetable Math Workout

Directions: Find the total number of fruits or vegetables and write the number in the blank next to it.

1.

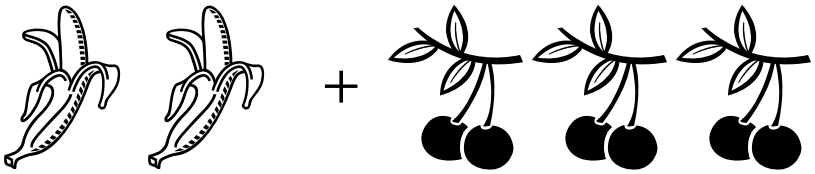

You have 2 bananas and 3 bunches of cherries. How much fruit do you have all together?

+ = _____

2.

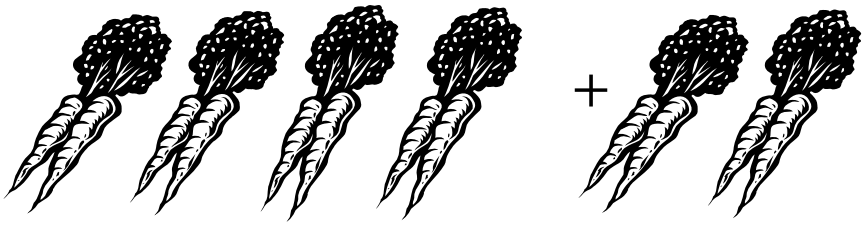

You picked 4 bunches of carrots from the garden. There are 2 bunches left in the garden. How many bunches are there all together?

+ = _____

3.

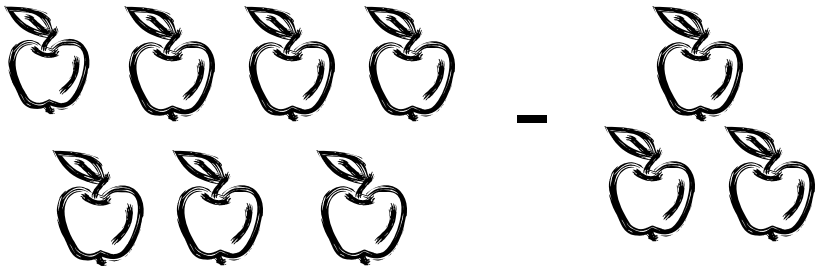

There are 7 apples all together and you eat 3. How many are left?

- = _____

4.

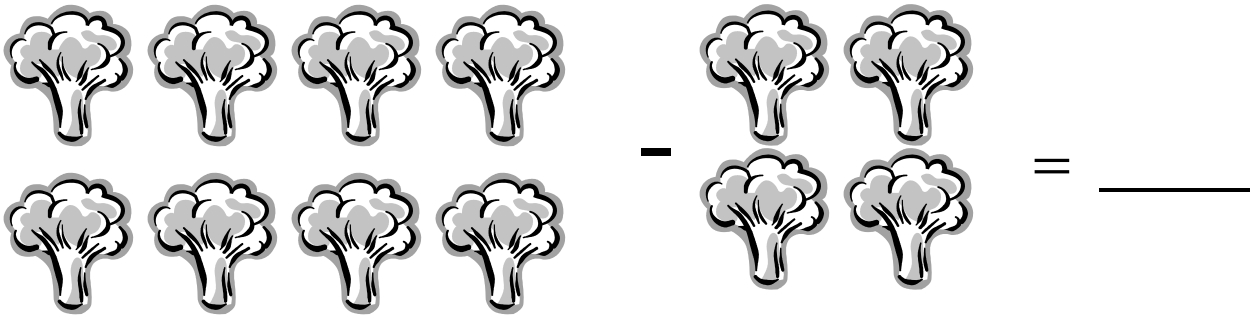

There are 8 bunches of broccoli in the store and you buy 4. How many are left?

5.

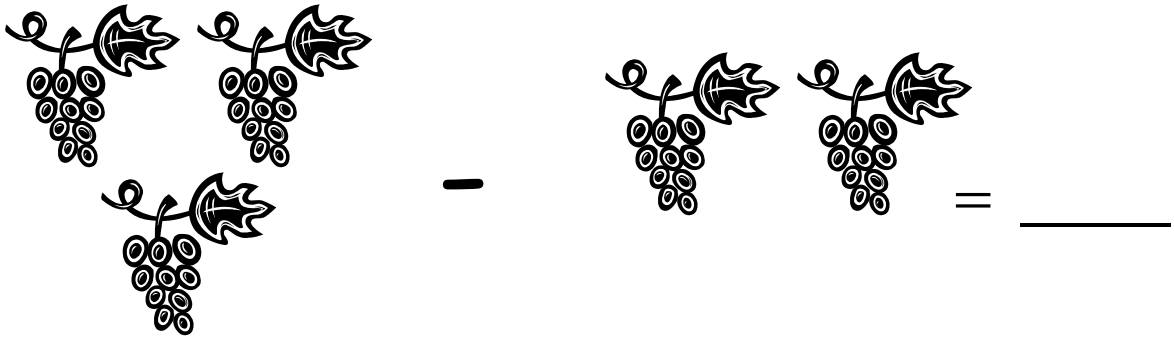

There are 3 bunches of grapes on the vine. You pick 2 bunches. How many are left?

6.

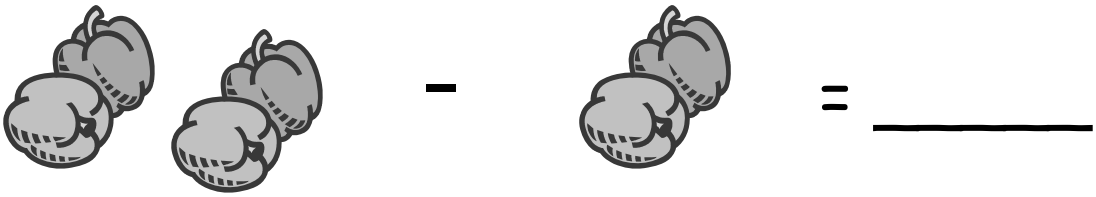

There are 4 green peppers. You eat 2. How many are left?